TOP

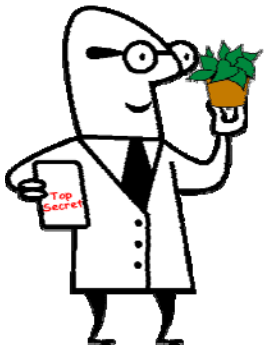

SECRET

Plant Journal

Name _____

Mission Start Date _____

Mission Completion Date _____

Task 1:
Diagram of a Seed

Directions:
Draw a seed. Label each part using the word bank below.

food source (cotyledon)	seed coat
embryo	primary root

Task 2:
Paragraph Writing

Directions: Write a paragraph that explains germination. In your paragraph, be sure to include:

- the definition of germination
- correct punctuation and capitalization

Task 3:

<u>Investigating Plant Parts</u>

Directions: Name each plant part and its function.

Plant Part	Function

Task 4:

<u>Photosynthesis</u>

Define photosynthesis and tell why it's important to a plant's survival.

_____

_____

_____

_____

_____

_____

_____

_____

_____

_____

_____

_____

_____

Task 5:
Diagram of a flower

Directions:
Draw a flower. Label each part using the word bank below

petal	stamen – anther, filament
ovule	
sepal	pistil – stigma, style, ovary

Task 6:
Pollination

Directions:
Define pollination. Provide three examples that explain how pollination occurs.

_____

_____

_____

_____

_____

_____

_____

_____

_____

_____

_____

_____